Shapes – 3

1.

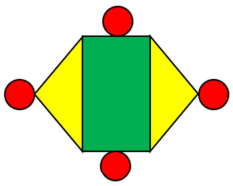

What is the name of shape which is having green color?

a) Circle
b) Triangle
c) Square
d) Rectangle

2.

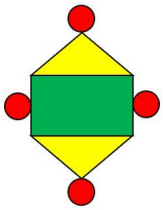

What is the name of shape which is having yellow color?

a) Circle
b) Triangle
c) Square
d) Rectangle

3.

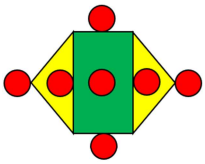

How many circles are there in the below given figure?

a) 3
b) 5
c) 7
d) 9

4.

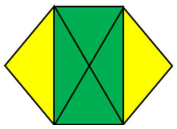

How many triangles are there in the below figure?

a) 7
b) 8
c) 9
d) 10

5. A rectangle has ____ number of curved lines?

a) 0
b) 1
c) 2
d) 3

Copyright © 2020 LetsPlayMaths.com. All Rights Reserved.

6.

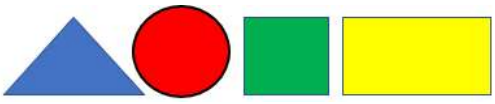

Which shape is having red color?

a) Circle

b) Triangle

c) Square

d) Rectangle

7.

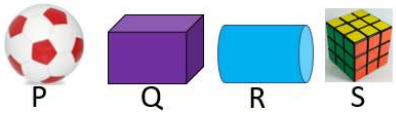

Which is a cylinder from the below given figure?

a) P

b) Q

c) R

d) S

8.

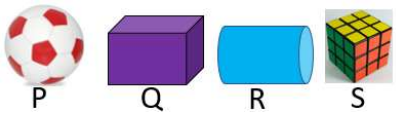

Which is a cuboid from the below given figure?

a) P

b) Q

c) R

d) S

9. Select the incorrect statement.

a) Shape of pen is mostly cylindrical

b) Mobile phone is mostly rectangular shape

c) Football is a circle

d) All water pipes are cylindrical

10.

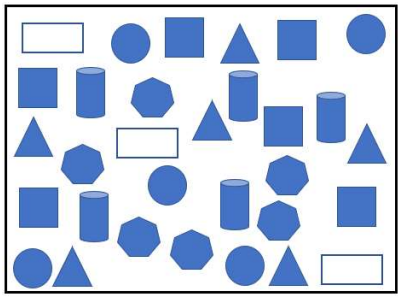

Total number of circle and triangles are _____.

a) 9

b) 10

c) 11

d) 12

Copyright © 2020 LetsPlayMaths.com. All Rights Reserved.