Shapes – 1

1.

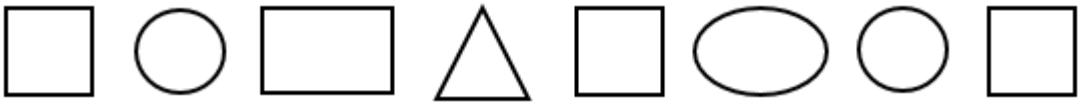

How many squares are present?

a) 1 b) 2

c) 3 d) 4

2.

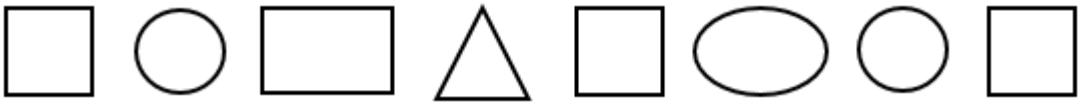

How many circles are present?

a) 1 b) 2

c) 3 d) 4

3.

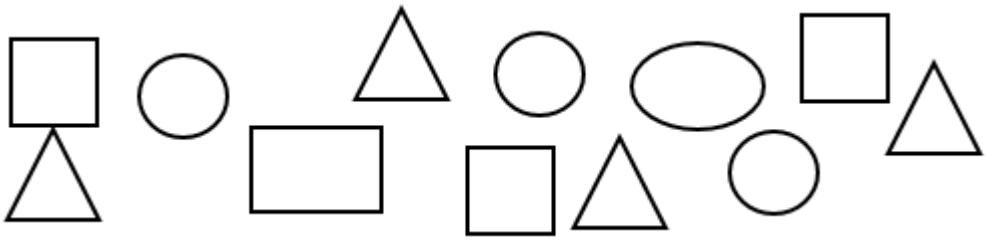

How many triangles are present?

a) 2 b) 3

c) 4 d) 5

4.

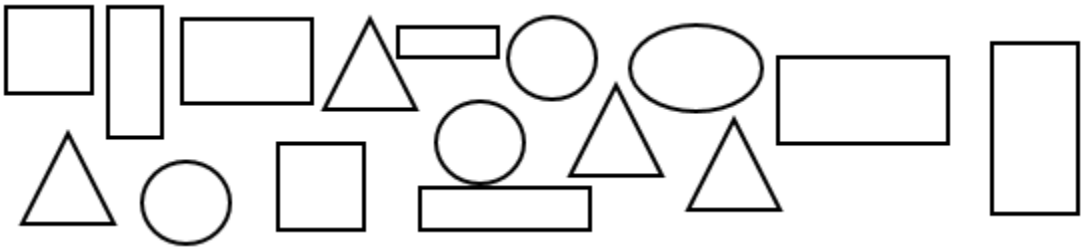

. How many rectangles are present?

a) 2 b) 3

c) 4 d) 5

Copyright © 2019 LetsPlayMaths.com. All Rights Reserved.

5.

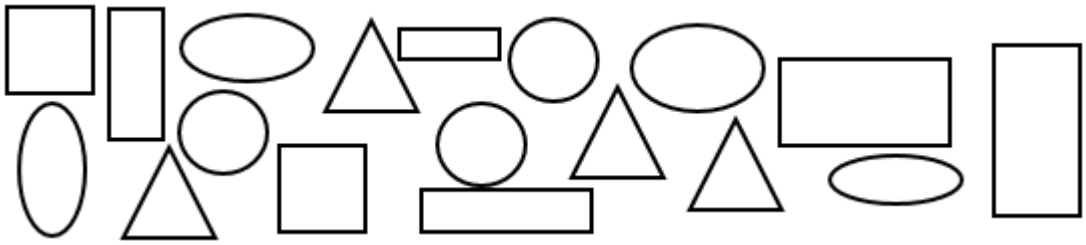

How many ovals are present?

a) 3 b) 4

c) 5 d) 6

6.

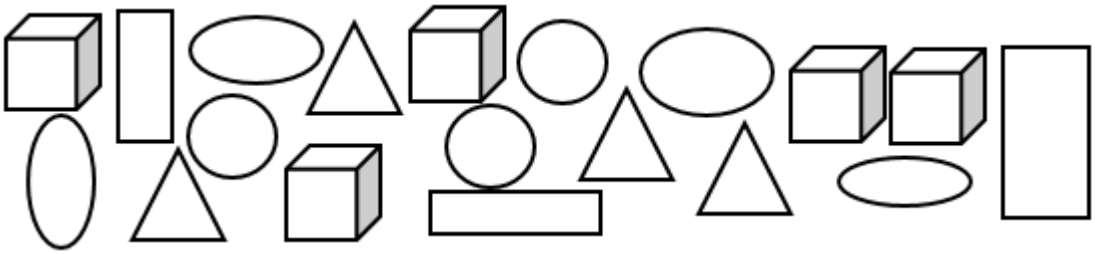

How many cubes are present?

a) 4 b) 6

c) 5 d) 7

7.

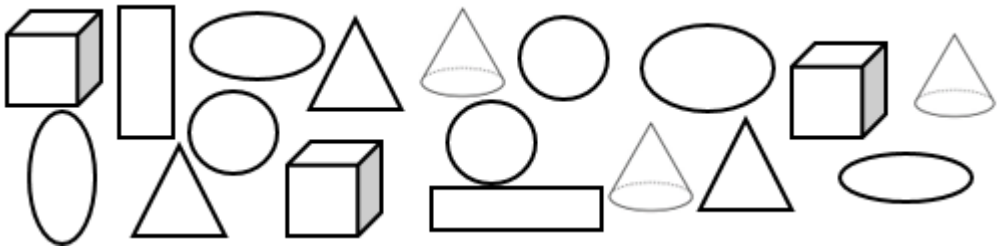

How many cones are present?

a) 1 b) 2

c) 3 d) 4

8.

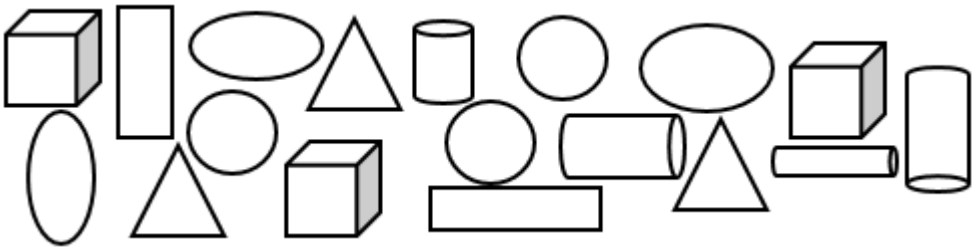

How many cylinders are present?

Copyright © 2019 LetsPlayMaths.com. All Rights Reserved.

a) 4 b) 5

c) 6 d) 7

9.

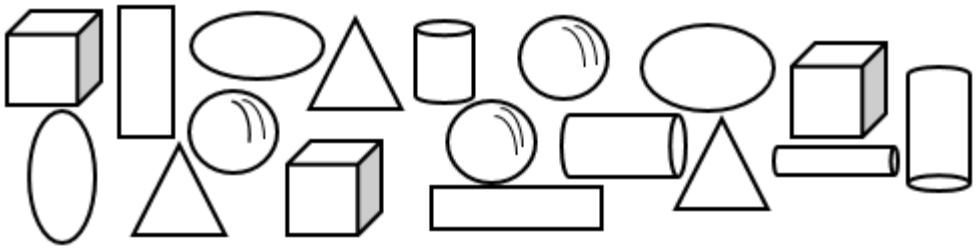

How many spheres are present?

a) 2 b) 3

c) 5 d) 4

10.

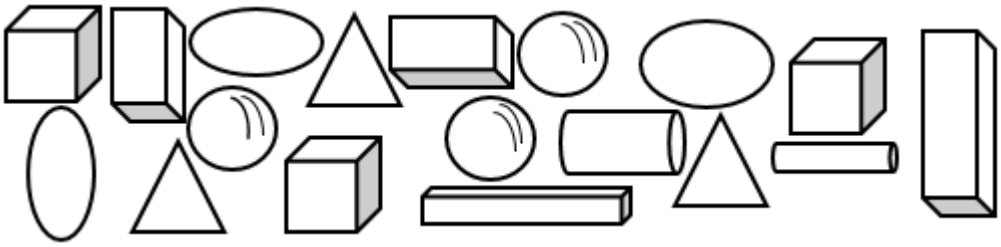

How many cuboids are present?

a) 2 b) 3

c) 4 d) 5

Copyright © 2019 LetsPlayMaths.com. All Rights Reserved.